Rounding Number Questions

homeworkhelpforkids.co.uk

1.

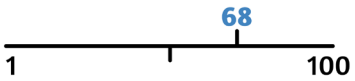

Round 68 to the nearest 100.
Use the number line to help you.

2.

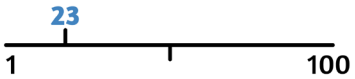

Round 23 to the nearest 100.
Use the number line to help you.

3. Round 572 to the nearest 1000.

4. Round 450 to the nearest 1000.

5. Round 1987 to the nearest 1000.

6. Round 1132 to the nearest 1000.

7. Round 2483 to the nearest 100.

8. Round 3464 to the nearest 10.

Find more worksheets and answers at homeworkhelpforkids.co.uk.